Name _____

Practice **5-4**

Understanding Fractions

Write the fraction that represents the shaded portion.

1.

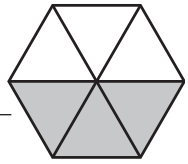

_____

2.

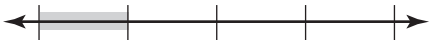

_____

3.

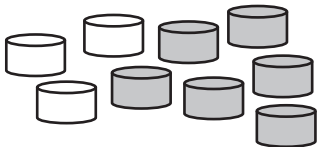

_____

4.

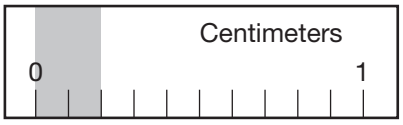

_____

Draw models of fractions.

5. Draw a set to represent $\frac{4}{10}$.

6. Draw a number line to represent $\frac{1}{6}$.

7.

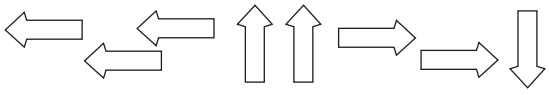

Write a Problem Write a fraction problem that can be solved using this model.

_____

8.

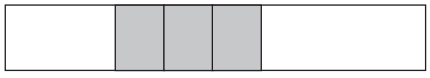

Writing to Explain Sharon drew this drawing to show $\frac{3}{5}$. Is her drawing correct? Explain why or why not.

_____

9.

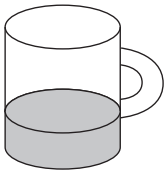

Estimation Which is the best estimate of how full the cup is?

A $\frac{3}{4}$ full

B $\frac{1}{2}$ full

C $\frac{1}{3}$ full

D $\frac{1}{8}$ full

Practice **5-4**

© Pearson Education, Inc. 6